The Pony Club Achievement Badges

Points of the Horse
Workbook

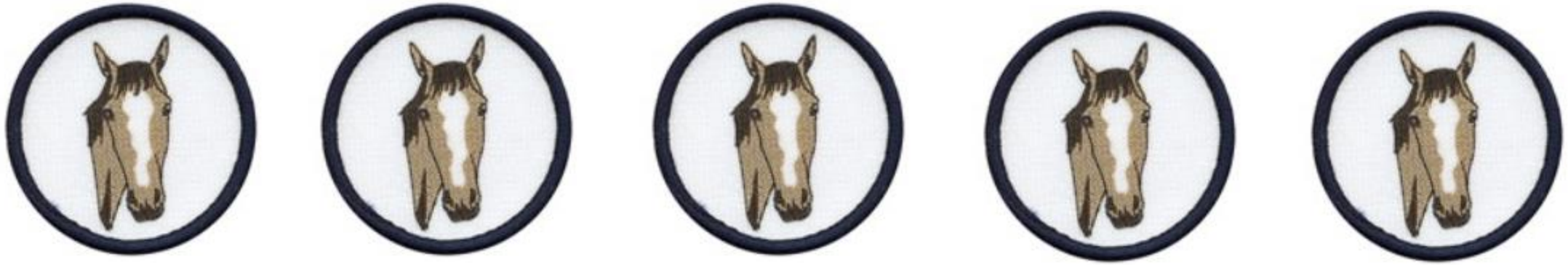

Name the missing points of the horse labelled 1 - 10.

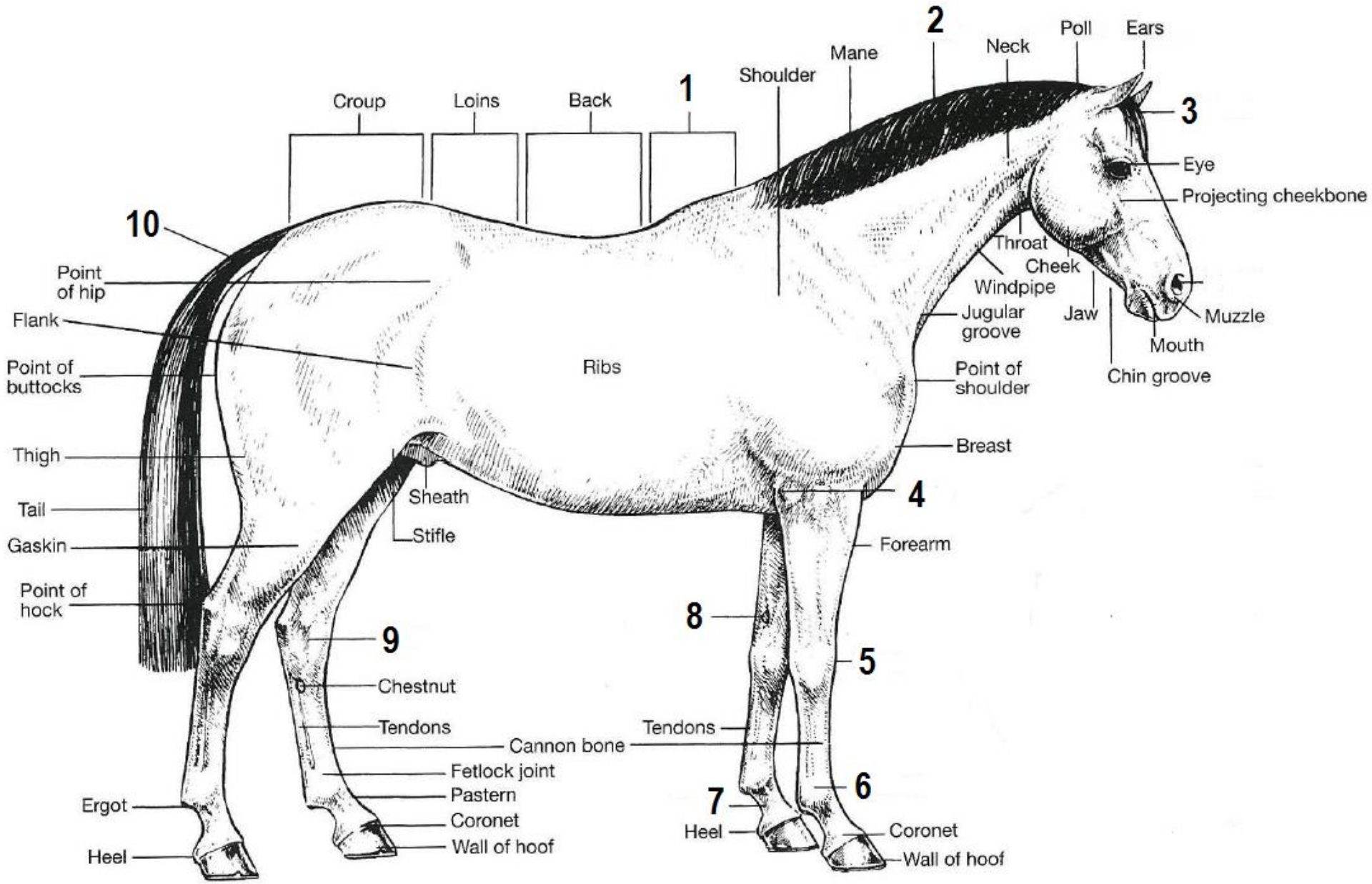

Numbers challenge - read each of the descriptions below and with reference to a horse identify the correct number.

1. The number of hocks.

Answer: _____

2. The number of nostrils.

Answer: _____

3. The number of thoracic vertebrae.

Answer: _____

4. The number of ribs.

Answer: _____

5. The number of frogs.

Answer: _____

6. The number of coronet bands.

Answer: _____

7. The number of stifles .

Answer: _____

8. The number of fetlocks.

Answer: _____

Now add all of your numbers together. What is the total?

Answer: _____

Name the colour of each of the horses below.

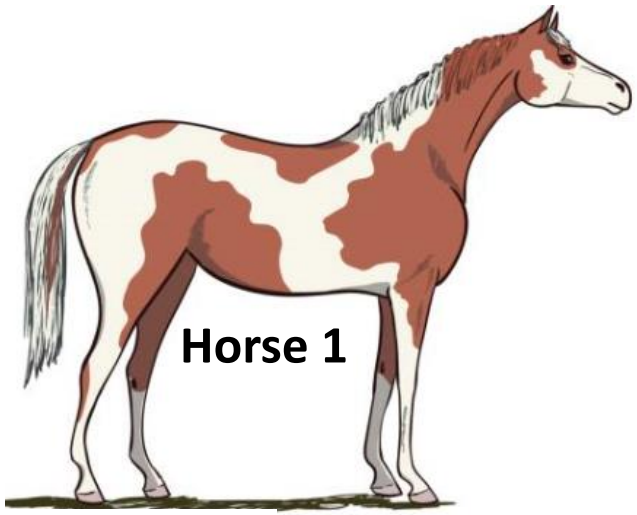

Horse 1

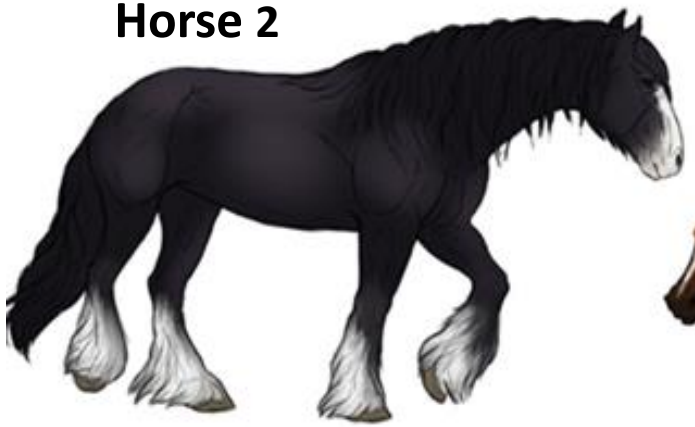

Horse 2

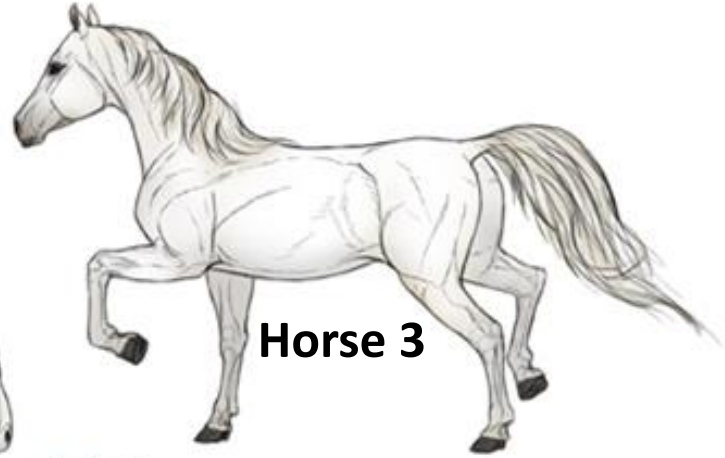

Horse 3

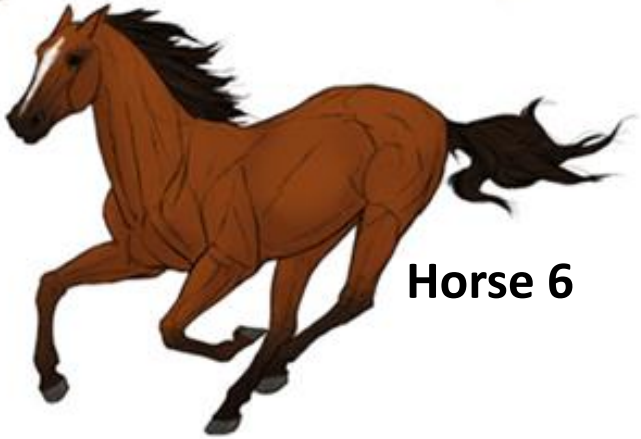

Horse 6

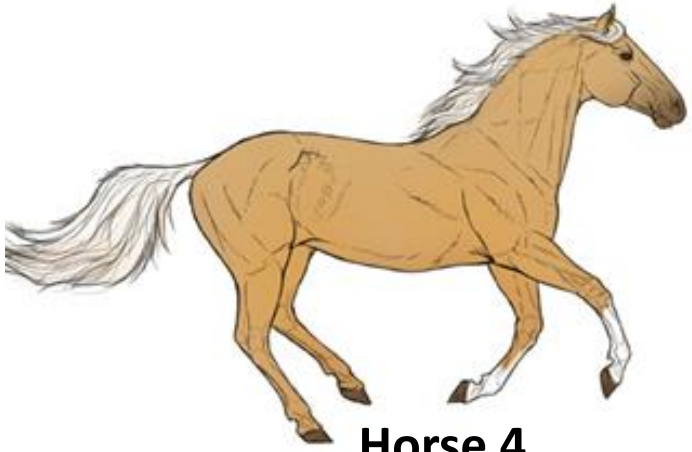

Horse 4

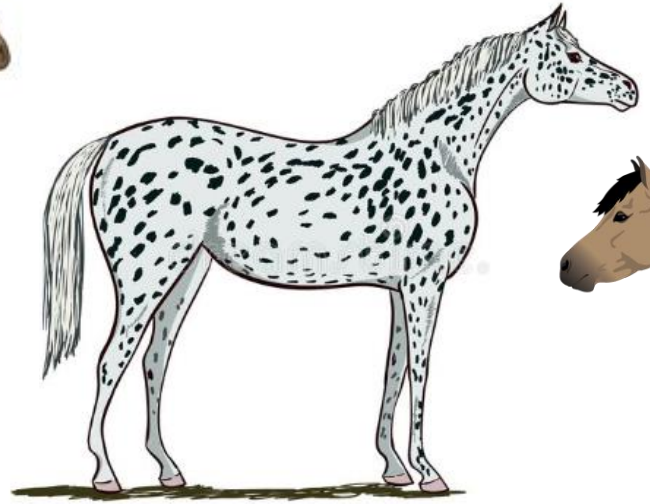

Horse 5

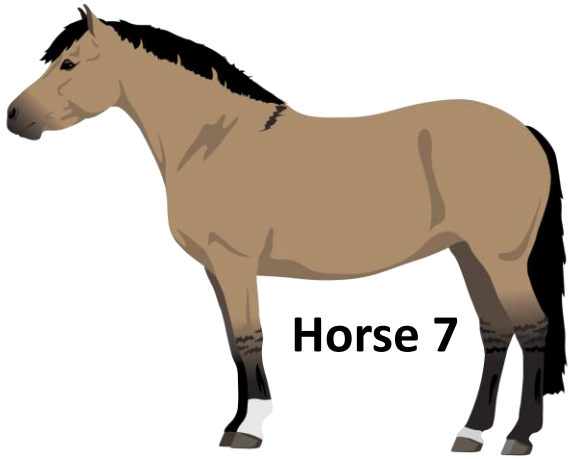

Horse 7

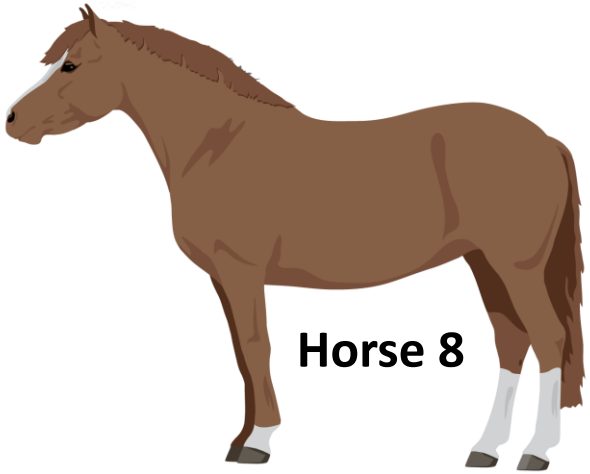

Horse 8

Read each of the descriptions below and identify the colour being described.

1. This horse is black and white.

Answer: _____

2. This horse has a white mane and tail, and a body that looks as though it is yellow in colour.

Answer: _____

3. This horse is brown and white.

Answer: _____

4. This horse is often called white. This colour can sometimes be described as dapple.

Answer: _____

5. This horse is spotty.

Answer: _____

Name each of the facial markings below.

Pony 1

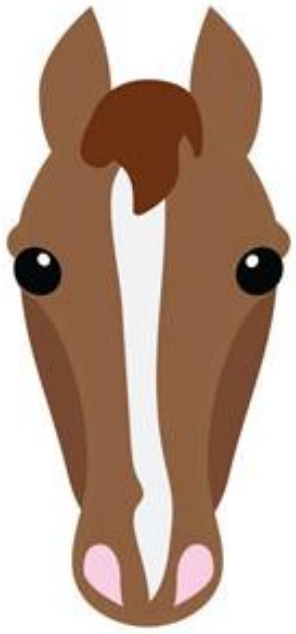

Pony 2

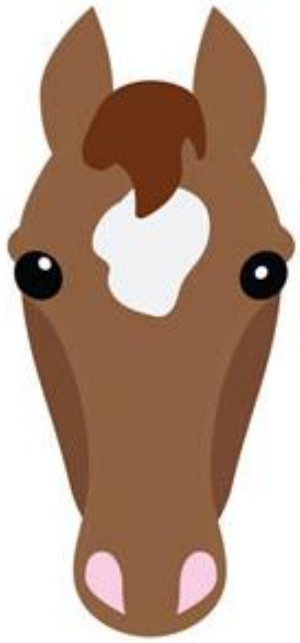

Pony 3

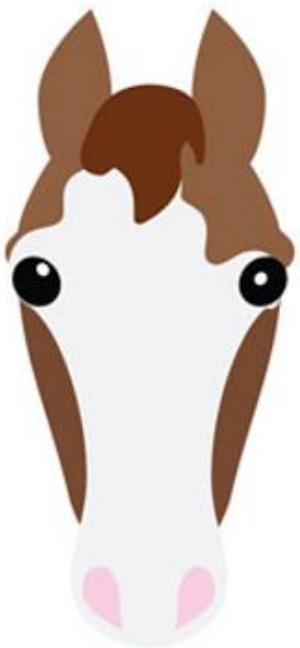

Pony 4

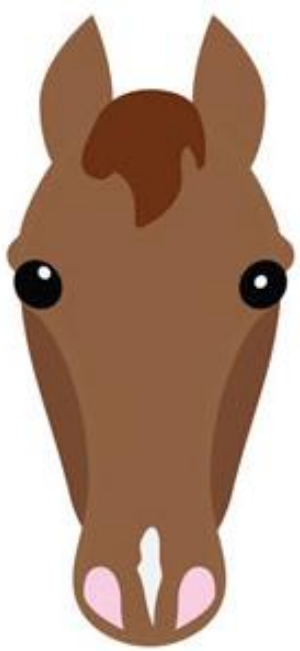

Pony 5

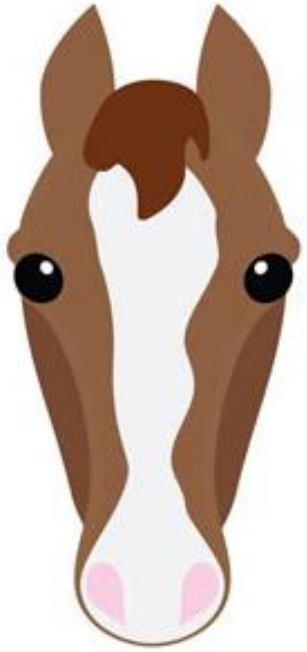

Identify the leg markings.

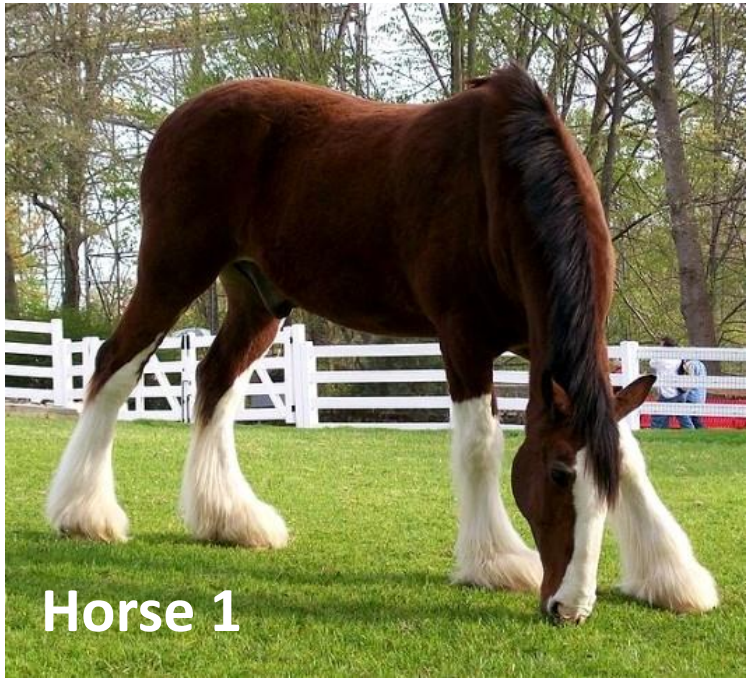

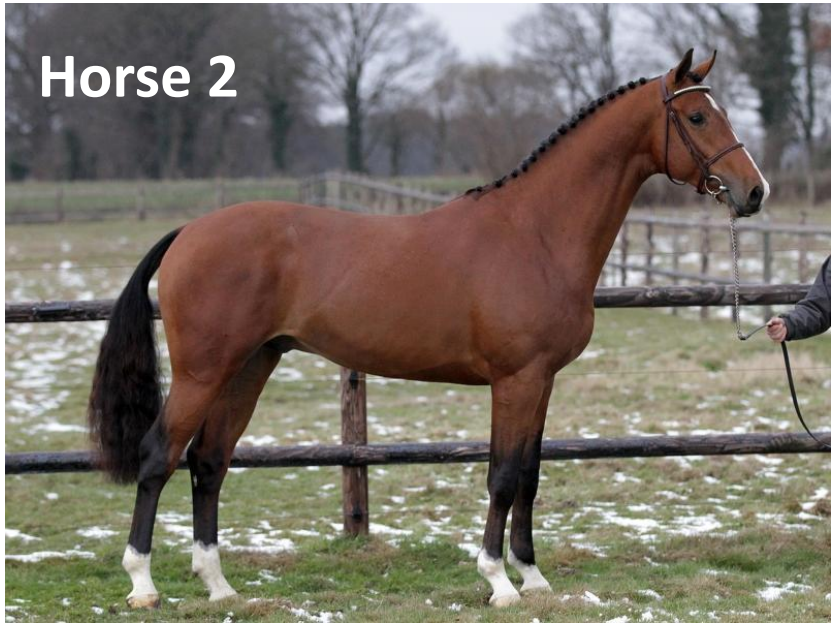

Which of these horses has socks?

Answer: _____

Which of these horses has stockings?

Answer: _____

1. Draw and colour in a picture of your horse / pony.

2. Label as many points of your horse / pony as you can.

Recap Task - Word search

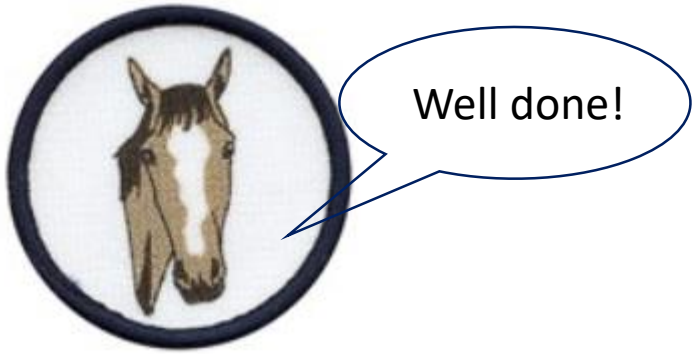

Complete the word search.

FETLOCK	FORELOCK
KNEE	MANE
RIBS	SHOULDER
CHEEK	DOCK
HOCK	HOOF
MUZZLE	NECK
TAIL	WITHERS

R	F	Y	T	S	H	E	K	P	L	A	S	J	G	L
Z	C	U	D	O	K	M	L	G	P	C	Q	W	Q	J
F	Z	T	C	T	C	E	H	Z	Q	O	N	G	D	M
X	O	K	V	I	O	D	J	O	Z	K	C	E	N	F
S	U	R	S	L	D	T	L	C	W	U	T	W	N	T
H	H	B	E	T	A	I	L	I	P	K	M	X	V	Q
O	S	H	W	L	E	H	T	K	L	B	N	E	K	P
U	K	B	D	K	O	H	F	Z	I	F	V	E	D	D
L	C	K	A	Y	E	C	M	Y	K	S	K	D	E	E
D	J	K	M	R	L	Z	K	K	E	I	A	A	N	H
E	T	A	S	O	S	Y	I	E	E	T	Z	A	T	O
R	R	C	P	G	M	B	D	G	H	H	M	O	I	O
K	C	O	L	T	E	F	I	O	C	V	V	G	Z	F
I	J	W	O	J	Y	H	D	R	L	Q	P	L	A	T
A	X	P	F	H	K	L	V	H	I	H	Z	Z	V	G